Leaving Certificate Examination, 2018

Sample paper prepared by Leamy Maths Community

Mathematics

Paper 1

Higher Level

Sunday 22 April

Paper written by J.P.F. Charpin and S. King

Name _____

Q1	Q2	Q3	Q4	Q5	Q6	Q7	Q8	Q9	Total

300 marks

Leamy Maths Community

Sample Instructions

There are two sections in this examination paper:

Section A	Concepts and Skills	150 marks	6 questions
Section B	Contexts and Applications	150 marks	3 questions

Answer questions as follows:

In Section A, answer all six questions.
In Section B, answer all three questions.

Write your answers in the spaces provided in this booklet. There is space for extra work at the back of the booklet. You may also ask the superintendent for more paper. Label any extra work clearly with the question number and part.

The superintendent will give you a copy of the booklet of *Formulae and Tables*. You must return it at the end of the examination.

You are not allowed to bring your own copy into the examination.

Marks will be lost if all necessary work is not clearly shown.

Answers should include the appropriate units of measurement, where relevant.

Answers should be given in simplest form, where relevant.

Write the make and model of your calculator(s) here:

Leamy Maths Community

Section A	Concepts and Skills	150 Marks

Answer **all six** questions from this section.

Question 1 (25 Marks)

(a)

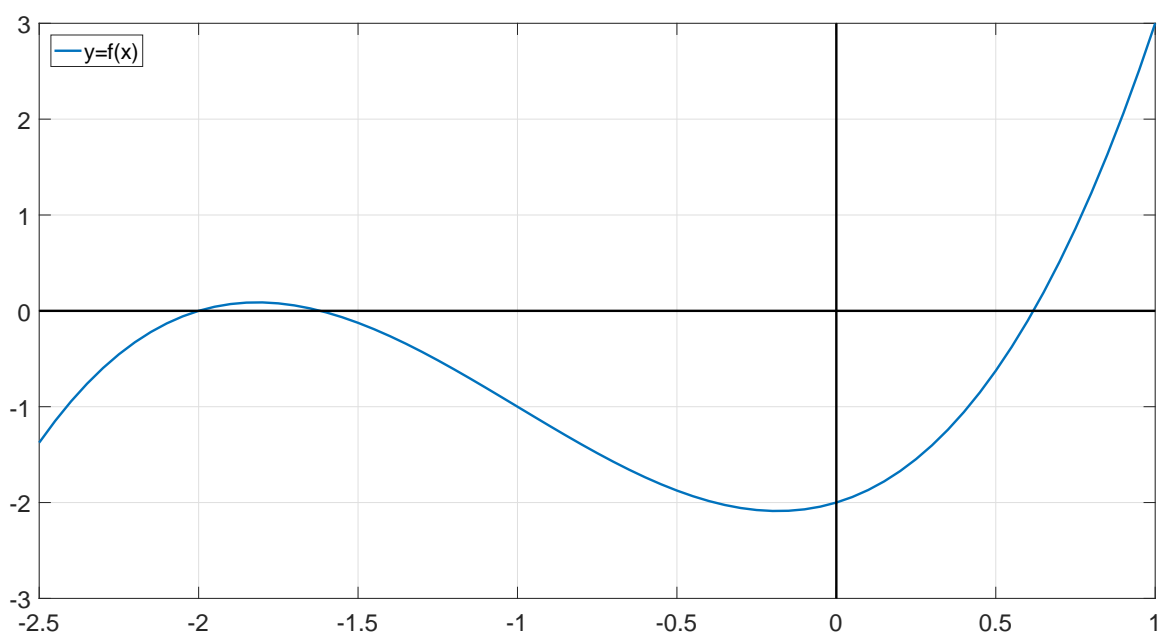

Using the graph below, identify a root x_0 of the function

$$f(x) = x^3 + 3x^2 + x - 2$$

Calculate $f(x_0)$ to check your answer.

Joe Maths Community

(b) Calculate the other solutions of the equation

$$x^3 + 3x^2 + x - 2 = 0$$

and express any irrational solution in the form $a + b\sqrt{c}$ where a, b and c are rational numbers.

Leamy Maths Community

(c) Hence calculate the solutions of the equation

$$x^6 + 3x^4 + x^2 - 2 = 0$$

Question 2 (25 Marks)

(a) Identify the turning points of function

$$f(x) = \frac{x^2}{x+1}$$

and specify if each tuning point is a minimum or a maximum

Leamy Maths Community

Leamy Maths Community

(b) What is the coefficient of the term independent of x in the expansion of

$$\left(2x - \frac{1}{x}\right)^8$$

Leamy Maths Community

Question 3 (25 Marks)

The percentage of battery available in a tablet is given by the function:

$$f(t) = Ae^{Bt}$$

where t is in hours.

At t=0, the tablet is fully charged ($f(0) = 100\%$). After 3 hours, at t=3, the tablet is 40.66% charged ($f(3) = 40.66\%$).

(a) Calculate A and B correct to 3 decimal places.

(b) How much battery will be available at time t=5 hours? Give your results correct to 3 decimal places.

Leamy Maths Community

(c) Calculate when the tablet will only have 10% battery left. Give your results correct to 3 decimal places.

(d) Calculate the rate of change of the battery at time t=4 hours. Give your result correct to 3 decimal places.

Leamy Maths Community

Question 4 (25 Marks)

Gráinne wants to have a lump sum when she retires. She decides to save €250 at the beginning of every month for 30 years.

(a) The bank offers an AER of 6%. Show that this corresponds to a rate of 0.487% per month.

(b) What is the value on the retirement date of a payment P made n months before the retirement?

Leamy Maths Community

(c) What will be the value of the fund when Gráinne retires if she makes equal monthly payments of €250 for 30 years? Give you result correct to the nearest Euro.

(d) How much should she pay every month if she wants to have the same sum available when she retires but only wants to pay for 20 years? Give you result correct to the nearest Euro.

Leamy Maths Community

Question 5 (25 Marks)

(a) Calculate the slope of the tangent at x=1 for the function

$$f(x) = \ln\left(1 + 2e^{x-1}\right)$$

Leamy Maths Community

(b) Differentiate the function

$$f(x) = 3x^2 + 4x - 5$$

using first principles.

Leamy Maths Community

Question 6 (25 Marks)

(a)

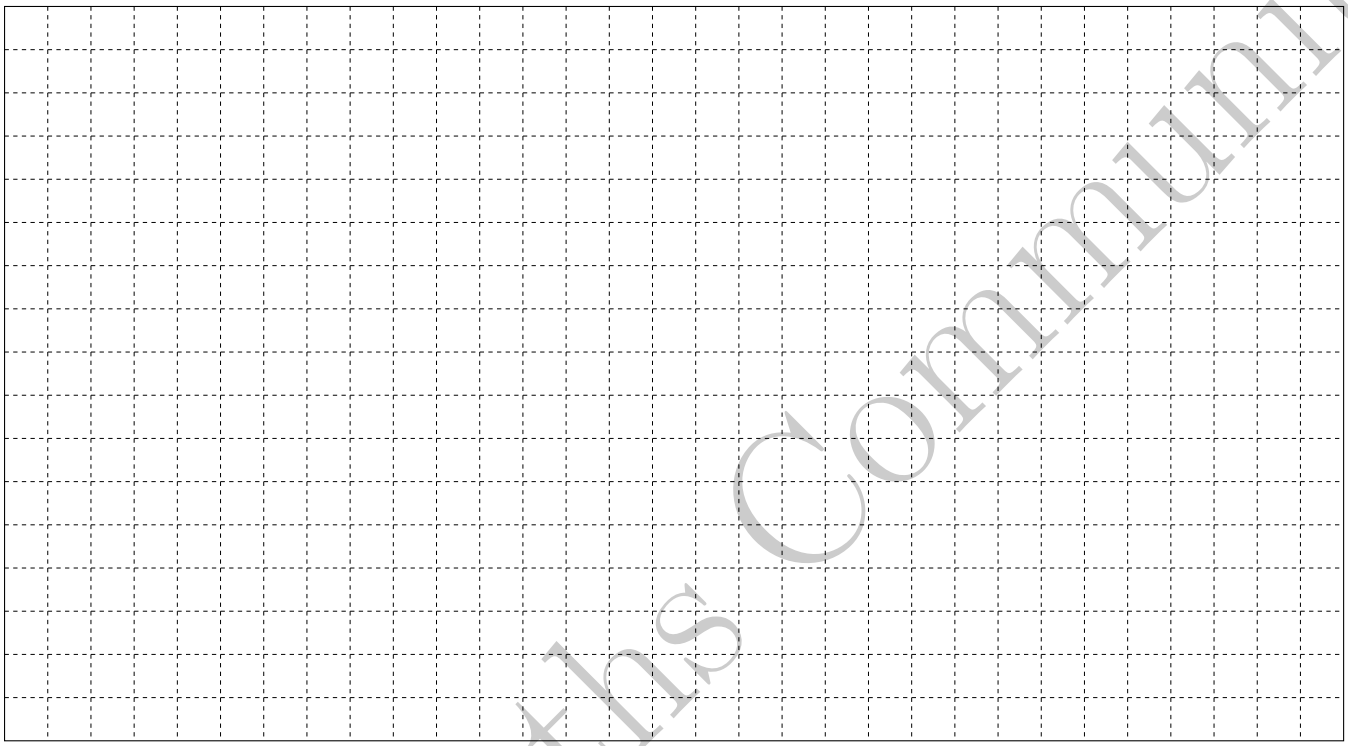

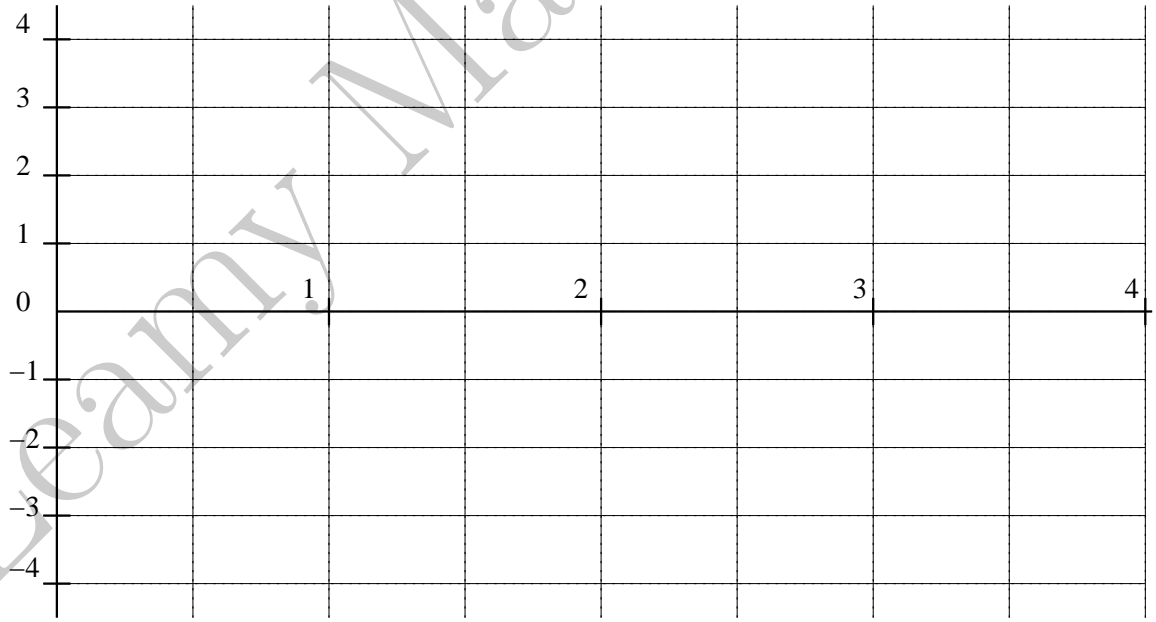

Plot the two functions $f(x)$ and $g(x)$ on the graph below.

$$f(x) = 2x^2 - 8x + 4 \qquad g(x) = x^2 - 4x + 1$$

Leamy Maths Community

(b) Identify where the two functions cross on the graph and verify this analytically.

(c) Calculate the area between the two functions.

Leamy Maths Community

Section B	Contexts and Applications	150 Marks

Answer **all three** questions from this section.

Question 7 (50 Marks)

Paul has to ingest a drug on a regular basis. The concentration of drug in the blood after ingesting a pill is given by the function

$$C(t) = 2te^{-t}$$

where t represents the time in hours and C(t) is the drug concentration in g/l.

(a)

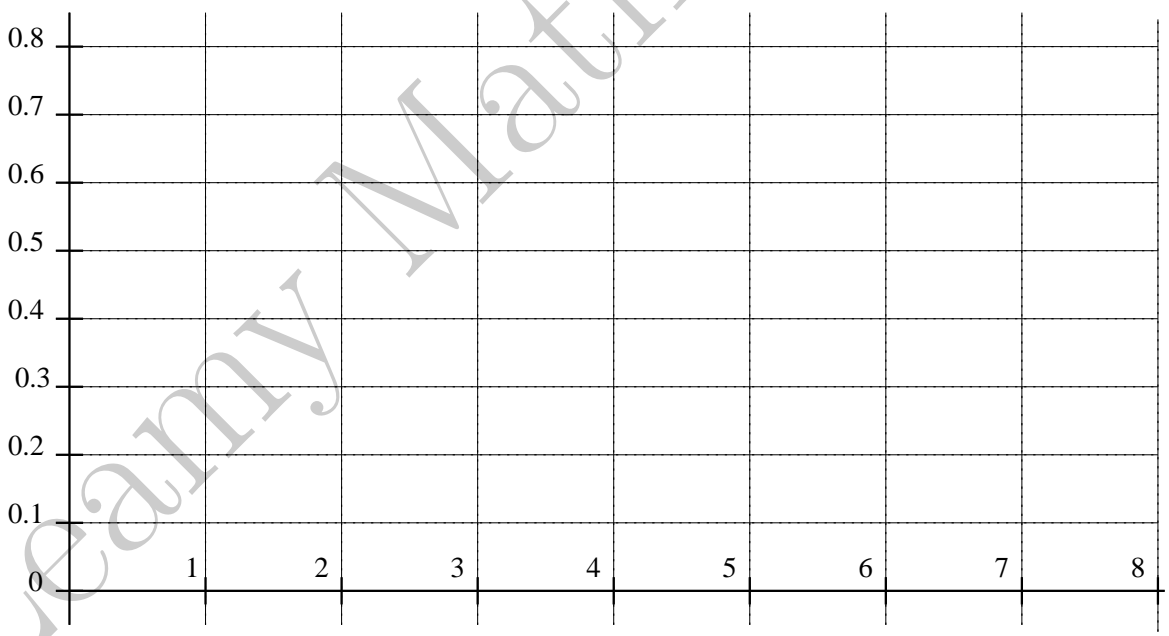

Plot the curve on the graph below.

0	1	2	3	4	5	6

Leamy Maths Community

(b) To make sure the drug is most effective, its concentration in the blood should be above 0.5 g/l. Using the curve, identify for what values of t the drug is effective. Justify you answer and if necessary use the function plot.

Leamy Maths Community

(c) As a precaution, it is recommended that Paul should not take another pill before the concentration of drug in blood reaches its maximum. Calculate the value of t when the concentration reaches its maximum. Calculate the value of the maximum and clearly identify this point on the curve.

(d) Hence identify for what values of t the concentration of the drug in the blood is increasing and decreasing.

Leamy Maths Community

(e) What happens to the function when $t \to \infty$? What does this mean for the curve and for the drug concentration?

(f) Paul has taken a pill at 10.00 and another pill at 12.00. What is the concentration of drug in Paul's blood at 13.00 and what will it be at 14.00?

Leamy Maths Community

Question 8 (50 Marks)

Origami or the art of paper folding has attracted a lot of attention from mathematicians. This sometimes leads to surprising results. Common belief is that you can not fold a piece of paper more than 7 or 8 times. In 2002, American high school student Britney Gallivan managed to fold a piece of paper 12 times, a record that was broken in 2012 by a group of students in Massachusetts who folded a piece of paper 13 times. In the following, you will investigate some of the mathematics associated with paper folding.

(a) Perfect paper folding.
You start with a square sheet of paper of size 1m×1m. This paper is 0.45mm thick. You fold it repetitively in alternate directions.

(i) Fill in the table below

No. of folds	0	1	2	3	4	5
No. of layers	1	2	4			
Area (m^2)	1	0.5	0.25			

(ii) Write a formula that describes the number of layers in terms of n, where n is the number times the sheet has been folded.

Leamy Maths Community

(iii) Show by induction that

$$a + a \cdot r + a \cdot r^2 + \ldots + a \cdot r^{n-1} = \frac{a\left(1 - r^n\right)}{1 - r}$$

Leamy Maths Community

(iv) A sheet of paper is 0.45mm thick. You lay down an unfolded sheet of paper, then add a sheet of paper which has been folded once on top of it, then put a sheet of paper which has been folded twice on top of it and so on. How many layers of paper are there in total if you repeat the process until you add a sheet of paper folded 10 times?

(v) If you continue the process described above, how many folded sheets of paper will you need to pile up to reach a height of 10m?

Leamy Maths Community

(b) Practical paper folding

It becomes more and more difficult to fold a sheet of paper once you have folded it a few times. The minimum length of a square paper sheet to be folded n times is given by:

$$W_n = \pi t 2^{3(n-1)/2}$$

where t is the thickness of the paper and n is the number of times the sheet of paper is folded

(i) If the paper has a thickness of 0.45mm, what is the length of paper required to match the record of folding the paper 13 times. Round up the result to the nearest metre.

(ii) According to the formula above, how many times can you fold a 0.1mm thick square sheet of paper 1.29m× 1.29m .

Leamy Maths Community

Question 9 (50 Marks)

On 31 January 2018, there was a total lunar eclipse. A lunar eclipse occurs when the Moon passes directly behind the Earth into its umbra (shadow). This can occur only when the Sun, Earth, and Moon are aligned exactly, or very closely, with the Earth in the middle. Similarly, a solar eclipse (as seen from planet Earth) occurs when the Moon passes between the Sun and Earth, and when the Moon fully blocks ("occults") the Sun. This can occur only when the Sun, Earth, and moon are aligned exactly, or very closely, with the Moon in the middle (information from Wikipedia). You can approximately determine potential dates of eclipses using complex numbers.

(a) Position of the Earth with respect to the Sun.
In this model, the Sun is at coordinates (0,0) and the position of the Earth is determined with the complex number

$$Z_E = 15\,(\cos t + i \sin t)$$

where t is the time in is in days. (Your calculator must be in **degrees**) and distances are scaled.

(i) Identify the modulus and the argument of Z_E.

(ii)

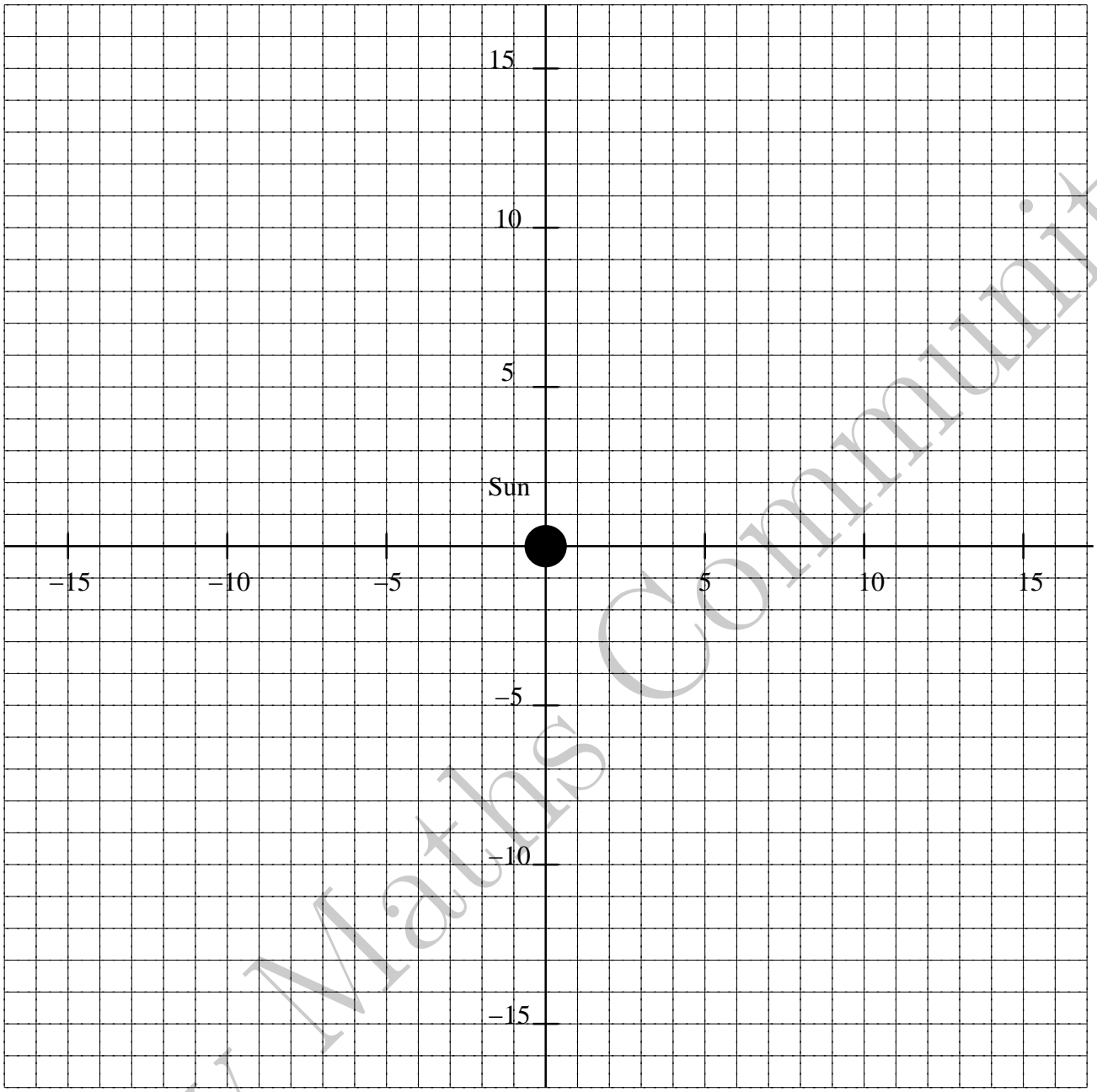

Calculate the position of the Earth at t=45 days, t=120 days and t=240 days and place them on the Argand diagram on the next page (calculate all results accurate to 2 decimal places). Identify the points clearly on the graph (Your calculator must be in **degrees**).

Leamy Maths Community

Leamy Maths Community

(iii) Calculate the straight line distance (modulus) between the position of the Earth at t=45 days and the position of the Earth at t=240 days accurate to 2 decimal places.

(b) Rotation of the Moon around the Earth
The position of the Moon with respect to the Sun is

$$Z_M = Z_E + Z_P$$

where

$$Z_P = 3\left(\cos 13t + i \sin 13t\right)$$

(Note the position is not up to scale but this does not affect results in the following).

(i) Identify the modulus and argument of Z_P

Leamy Maths Community

(ii) Calculate the position of the Moon at t=45 days, t=120 days and t=240 days and place them on the Argand diagram on the previous page (calculate all results accurate to 2 decimal places). Identify the points clearly on the graph. For which of these values of t are the Sun, Earth and Moon aligned in this order? (Your calculator must be in **degrees**).

(iii) Show that

$$\frac{Z_M}{Z_E} = 1 + \frac{Z_P}{Z_E}$$

Leamy Maths Community

(iv) You can show that when $\frac{Z_M}{Z_E}$ is a real number, then the Sun the Earth and the Moon are aligned. Calculate the modulus and argument of $\frac{Z_P}{Z_E}$ using the polar form and then using your answer for question (iii), express the fraction $\frac{Z_M}{Z_E}$ in the form

$$\frac{Z_M}{Z_E} = a + ib, \quad a \in \mathbb{R}, \quad b \in \mathbb{R}$$

(v) Solve the equation

$$\sin 12t = 0$$

Give all answers for $0 \leq t \leq 180$. How often do you expect to see an eclipse according to the solutions.

Leamy Maths Community

(vi) Using the solutions of the previous question, calculate the calendar dates corresponding to the values of t you identified assuming t=0 corresponds to the 31 of January.

(vii) In 2018, eclipses or partial eclipses occur on 31 January, 15 February, 13 July, 28 July and 11 August. Did you get some of these dates (or close enough)? Why do you think eclipses do not occur for all the dates you identified?

Leamy Maths Community

Rough Work

Leamy Maths Community

Rough Work

Leamy Maths Community

Rough Work

Leamy Maths Community