Junior Certificate Examination, 2019

Sample paper prepared by Leamy Maths Community

Mathematics

Paper 2

Higher Level

28 April 2019

Paper written by J.P.F. Charpin and S. King

Name _____

Q1	Q2	Q3	Q4	Q5	Q6
Q7	Q8	Q9	Q10	Q11	Total

300 marks

Leamy Maths Community

Sample Instructions

There are 11 questions on this examination paper. Answer all questions:

Questions do not necessarily carry equal marks. To help you manage your time during this examination, a maximum time for each question is suggested. If you remain within these times, you should have about 15 minutes left to review your work.

Write your answers in the spaces provided in this booklet. You may loose marks if you do not do so. There is space for extra work at the back of the booklet. You may also ask the superintendent for more paper. Label any extra work clearly with the question number and part.

The superintendent will give you a copy of the booklet of Formulae and Tables. You must return it at the end of the examination.

You will lose marks if all necessary work is not clearly shown.

Answers should include the appropriate units of measurement, where relevant.

Answers should be given in simplest form, where relevant.

Write the make and model of your calculator(s) here:

Leamy Maths Community

Question 1 (Suggested maximum time: 10 minutes)

Consider the line $\mathcal{L}$: $y = 2x - 1$.

(a)

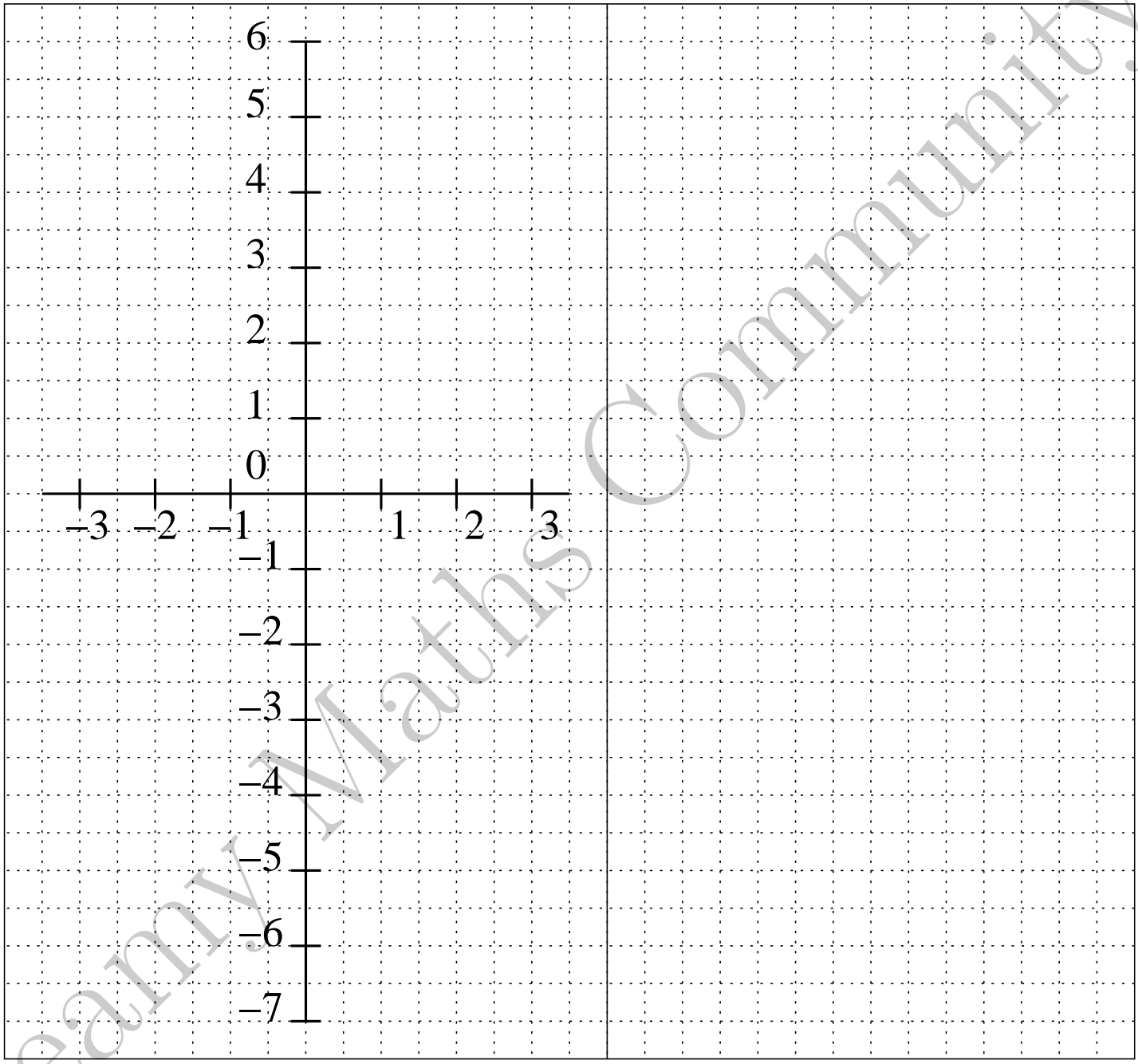

Plot the line $\mathcal{L}$ on the graph.

x	-3	-2	-1	0	1	2	3
y							

Leamy Maths Community

(b) Calculate the coordinates of the points where the line crosses the x and y axis.

(c) Explain how you can verify your results on the graph

(d) Line D_1 is parallel to $\mathcal{L}$ and line D_2 is perpendicular to $\mathcal{L}$. Fill in the table below and justify your answer.

Line	$\mathcal{L}$	D_1	D_2
Slope			

Leamy Maths Community

Question 2 (Suggested maximum: 20 time minutes)

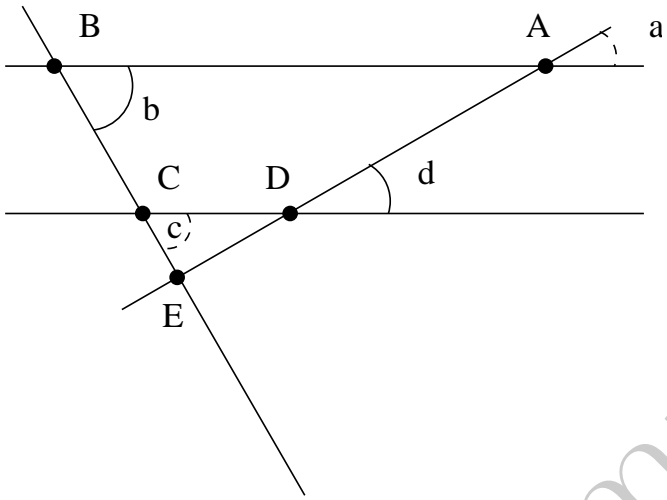

The two lines (AB) and (CD) are parallel

(a) Why do the angles $< a$, $< b$, $< c$, $< d$ verify $< a =< d$ and $< b =< c$?

(b) $< a = 30°$. Calculate $< BAD$.

Leamy Maths Community

(c) $< b = 60°$. Show that ABE is a right angle triangle.

(d) Show that the two triangles ABE and CDE are similar

(e) $|AB| = 9\text{cm}$, $|BE| = 6\text{cm}$, $|BC| = 4\text{cm}$

(i) Calculate the distance $|AE|$. Give your result in the form $a\sqrt{b}$, a, b $\in \mathbb{N}$.

Leamy Maths Community

(ii) Calculate the distance $|CD|$.

Question 3 (Suggested maximum time: 15 minutes)

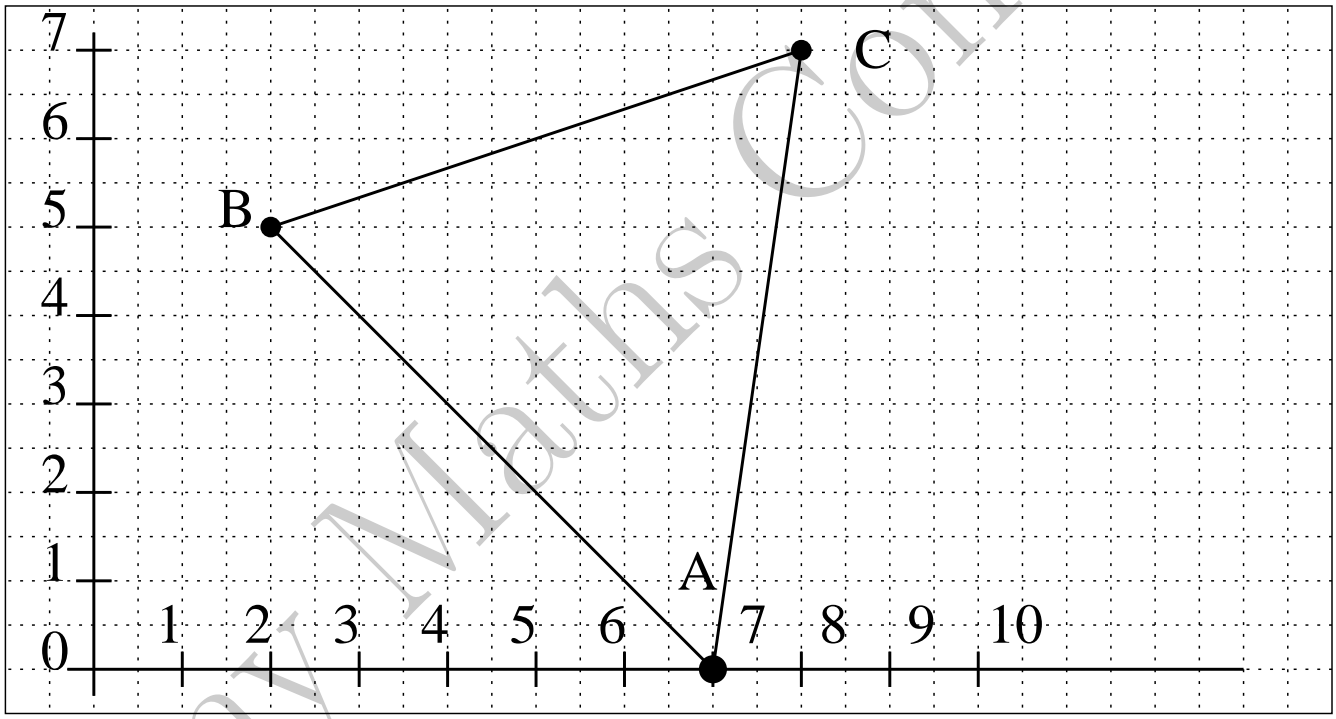

The co-ordinate diagram below shows the triangle ABC.

(a) Write down the co-ordinates of the points A, B and C.

A=(,), B=(,), C=(,)

Leamy Maths Community

(b) Calculate the co-ordinates of point D, the midpoint of $[BC]$. Put the point on the graph.

(c) Calculate the distances $|BC|$ and $|AD|$.

Leamy Maths Community

(d) Calculate the slopes of lines (BC) and (AD) and show that the two lines are perpendicular.

(e) Calculate the area of triangle ABC.

Leamy Maths Community

Question 4

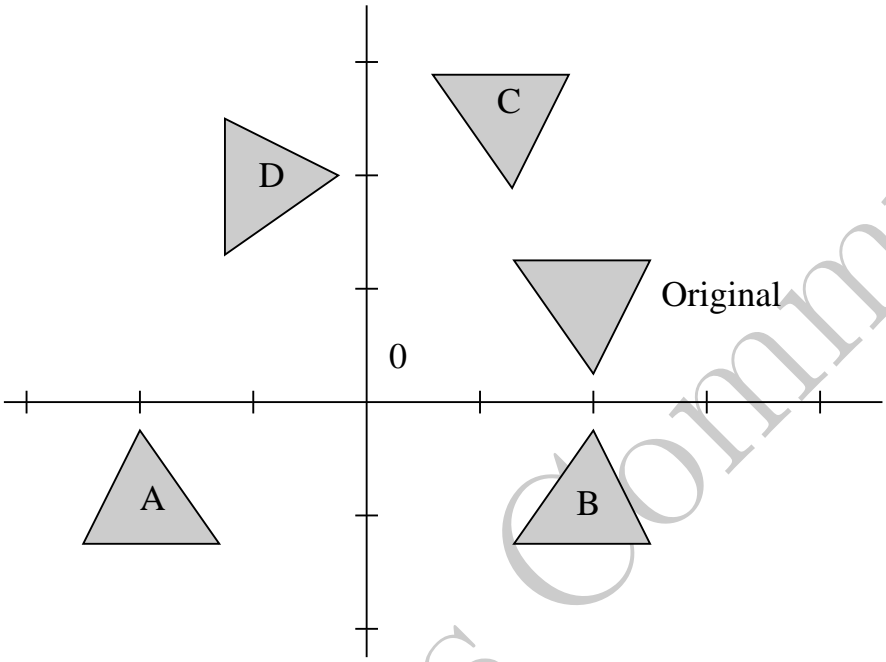

(Suggested maximum time: 5 minutes)

The co-ordinate diagram above shows an original shape and its image under five transformations. Complete the table below, each letter must be used once only. Justify your answer using the box on the next page.

Central symmetry in (0, 0)	
Rotation about (0, 0)	
Translation	
Axial symmetry	

Leamy Maths Community

Question 5

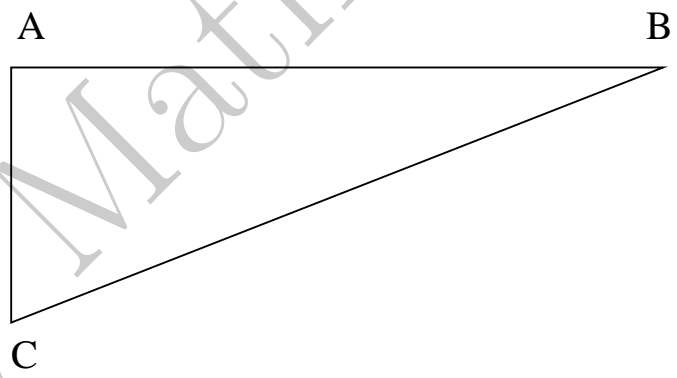

(Suggested maximum time: 10 minutes)

Triangle ABC is a right angle triangle with $|AB| = 8$cm, $|AC| = 6$cm and $|BC| = 10$cm.

Leamy Maths Community

(a) Calculate $\cos < ABC$ and $\sin < ABC$. Express you results in the form a/b where $a, b \in \mathbb{N}$

(b) Without using your calculator, calculate $\cos^2 < ABC + \sin^2 < ABC$

(c) Calculate the value in degrees of angle $< ABC$ correct to 4 decimal places.

(d) Write this result in DMS format(i.e. degrees, minutes, and seconds).

Leamy Maths Community

Question 6

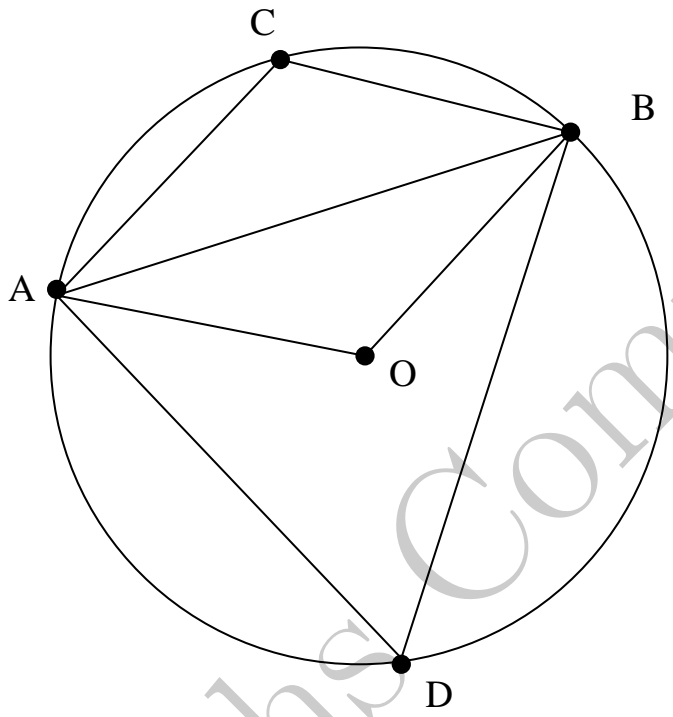

(Suggested maximum time: 10 minutes)

The diagram below shows the two triangles ABO and ABC. O is the centre of the circle and the and the angle $< OAB = 35°$. Calculate the value of the angles $< AOB$, $< ADB$ and then $< ACB$. Show all your working out.

Leamy Maths Community

Question 7 (Suggested maximum time: 10 minutes)

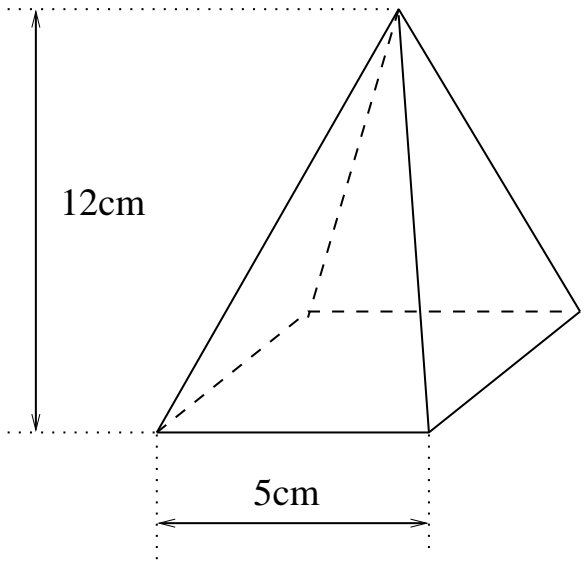

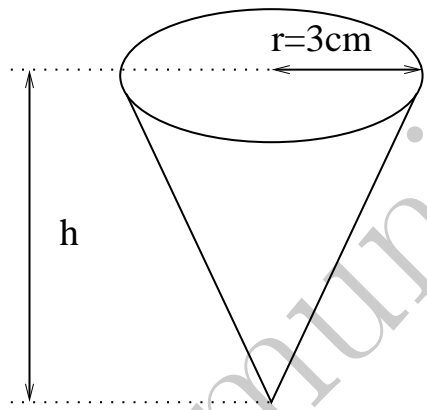

(a) Calculate the volume of the pyramid with a square base shown above.

(b) Calculate the height h of the cone shown above if the volume of the cone is V=15π cm^3.

Leamy Maths Community

Question 8 (Suggested maximum time: 15 minutes)

In a bookshop, the black, blue, green and red pens are mixed. You pick a pen randomly. The probability of picking a black pen is $\frac{2}{9}$, the probability of picking a blue pen is $\frac{4}{9}$ and the probability of picking a red pen is $\frac{2}{9}$

(a) Calculate the probability of picking a green pen.

(b) Calculate the probability of picking a black or a red pen.

(c) There are 90 pens in the box. Calculate the number of pens of each color.

Leamy Maths Community

(d) 10 blue pen and 20 black pen are added in the box.

(i) Calculate the new number of pens in the box for each colour.

(ii) What is the new probability of picking up a blue pen. Give you results in the format $\frac{a}{b}$ where a, b $\in \mathbb{N}$

Leamy Maths Community

Question 9 (Suggested maximum time: 15 minutes)

Kate owns a shop. She wants to know if people spend the same amount of money in the morning and in the afternoon. She collects the following data

- Morning: 141, 192, 178, 153, 182, 145, 175, 184, 147, 168, 155, 157, 184, 147, 197.
- Afternoon: 145, 185, 141, 151, 186, 154, 189, 151, 186, 172, 179, 165, 157, 190, 154.

(a) Represent the data using the back to back stem leaf diagram below.

Morning		Afternoon
	14	
	15	
	16	
	17	
	18	
	19	

(b) Find the median for both morning and afternoon.

Leamy Maths Community

(c) Calculate the mean for morning and afternoon.

(d) Calculate the inter quartile range for morning and afternoon.

(e) Do customers in the morning and afternoon spend the same amount?

Leamy Maths Community

Question 10 (Suggested maximum time: 10 minutes)

The amount of time students spend on a computer daily is described in the table below

0-60 min	60-120 min	120-180 min	180-300 min
7	21	18	5

(a) Use mid-interval values to estimate the mean time it takes students to come to school. Give your answer correct to one decimal place.

(b) On average, students actually spend 125 minutes on their computer. Why is this value different form the value you calculated in the previous questions?

Leamy Maths Community

Question 11 (Suggested maximum time: 15 minutes)

A survey is carried out among students in a school about their favourite pet.

- 30 students preferred dogs,
- 24 students preferred cats,
- 12 students preferred bunnies,
- 14 students preferred another type of pet.

(a)

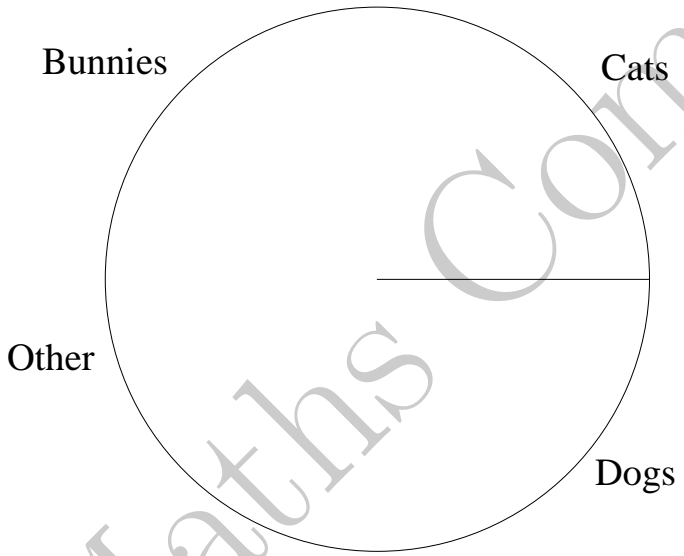

Represent the data in a pie chart. Justify your results in the box on the next page.

	Dogs	Cats	Bunnies	Other	Total
Number of students	30				
Angle	135				360

Leamy Maths Community

(b) What percentage of students preferred a pet dog?

(c) What is the difference in percentage between the number of people preferring a cat and the number of people preferring bunnies?

Leamy Maths Community

(d) If approximately 14.3% of people who prefer another type of pet actually prefer donkeys, how many donkey lovers are there in the school?

(e) If a person is chosen randomly, what is the probability that the student's favourite pet is a cat or a dog?

Leamy Maths Community

Rough Work

Leamy Maths Community

Rough Work

Leamy Maths Community